Name _____ Date _____

1. The following solids are made up of 1 cm cubes. Find the total volume of each figure, and write it in the chart below.

A. 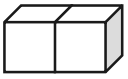

B. 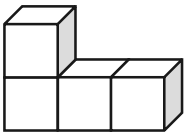

C. 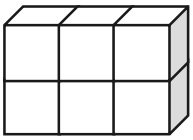

D. 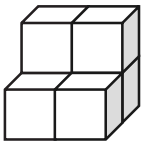

E. 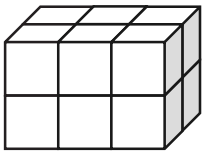

F. 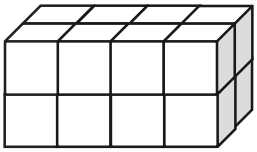

Figure	Volume	Explanation
A		
B		
C		
D		
E		
F		

©2015 Great Minds. eureka-math.org
G5-M5-SE-1.3.1-10.2015

2. Draw a figure with the given volume on the dot paper.

a.

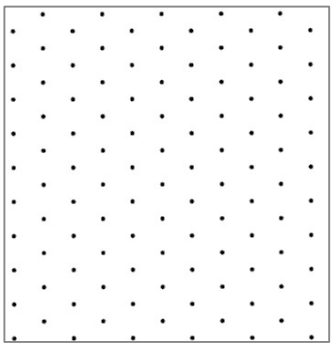

3 cubic units

b.

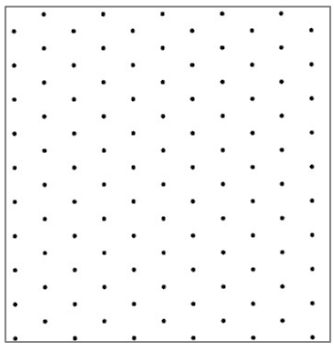

6 cubic units

c.

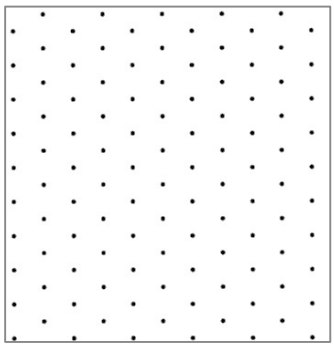

12 cubic units

3.

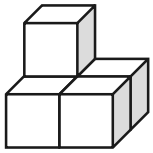

John built and drew a structure that has a volume of 5 cubic centimeters. His little brother tells him he made a mistake because he only drew 4 cubes. Help John explain to his brother why his drawing is accurate.

4.

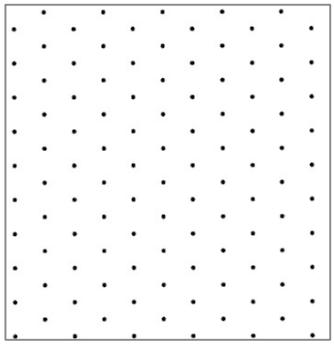

Draw another figure below that represents a structure with a volume of 5 cubic centimeters.

©2015 Great Minds. eureka-math.org
G5-M5-SE-1.3.1-10.2015